N4 Applications of Maths – Area and Perimeter 1

1. Write down the area of these shapes. Each square covers an area of 1 cm^2.

(a)

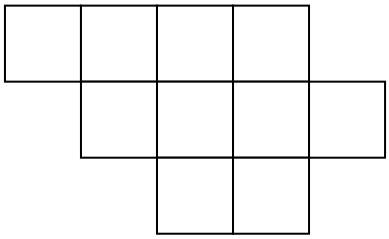

(b)

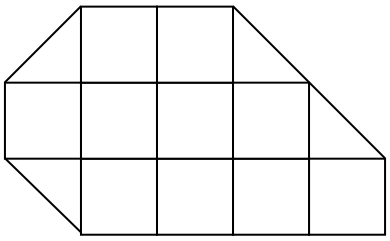

2. Find the area of the following rectangles and triangles:

(a)

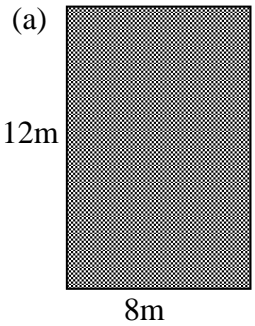

(b)

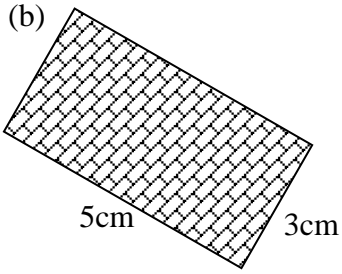

(c)

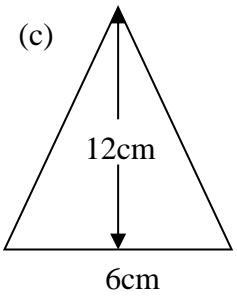

(d)

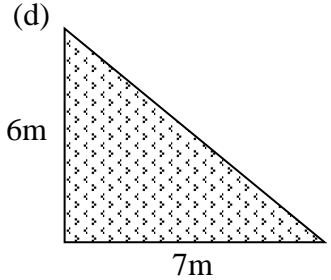

3. Find the area **and** perimeter of the following composite shapes:

(a)

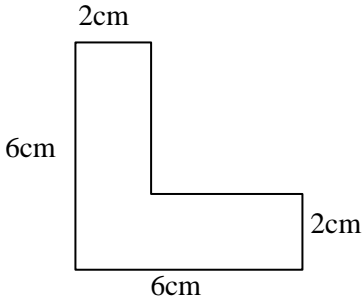

(b)

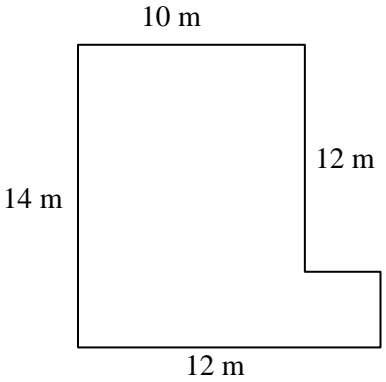

(c)

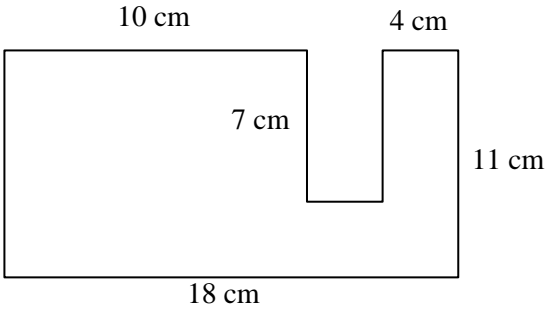